PIPING & DRUMMING QUALIFICATIONS BOARD

BASS & TENOR DRUM LEVEL 2

Time Allowed — 1 Hour

1 Complete the table below on **note names, duration** and **note values**.

The first row in the table has been done for you.

Note	Pitch Name	Duration Name	Duration Value
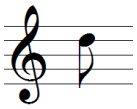	**D**	**Quaver**	**1/8 note**
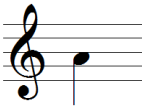	**A**		
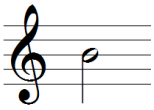			**1/2 note**
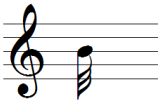	**B**		
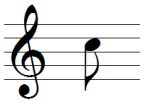		**Quaver**	
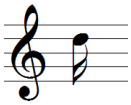	**D**		
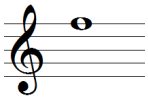			**Whole Note**

/12

2 (a) On each blank stave below, write the note specified.

(i)

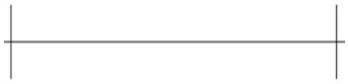

quaver (1/8 note)

(ii)

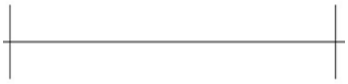

semi-breve (whole note)

(iii)

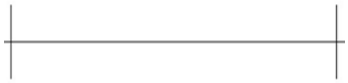

minim (1/2 note)

(iv)

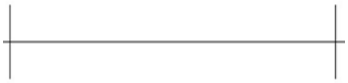

crotchet (1/4 note)

/8

(b) Using lines match each note type to a note duration (value).

Note Type	Note Duration
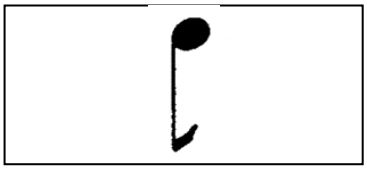	Half note
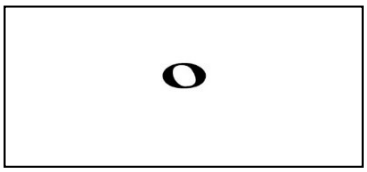	Whole note
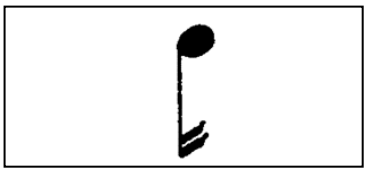	Sixteenth note
	Eighth note

/3

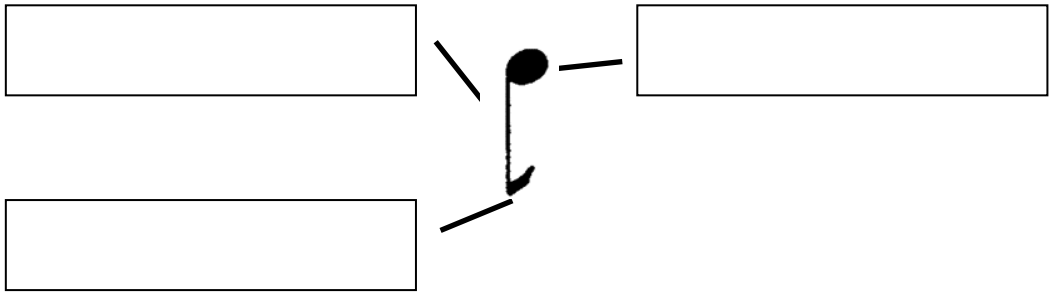

3 The following diagram shows a quaver note. Using the boxes, correctly label the Note Head, the Stem and the Tail of the note.

/3

4 (a) What happens to a note when you place a dot after it?

_____

_____

/2

(b)

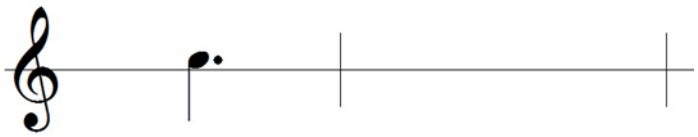

On the stave below, write two notes that would equal the value of the dotted crotchet shown.

/2

5 (a) Use the space below to draw a single line stave. /1

(i) Divide the stave into 4 equal bars using barlines. /1

(ii) Draw the Bass Clef in the correct position on the stave. /2

(b) In each bar on the stave you have drawn, write a single note, notes or note group that are equal in value to two crotchet beats.

(Please show a different example in each bar) /4

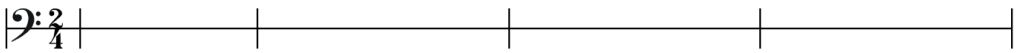

6 On the stave below, show how a line of music would be repeated.

/2

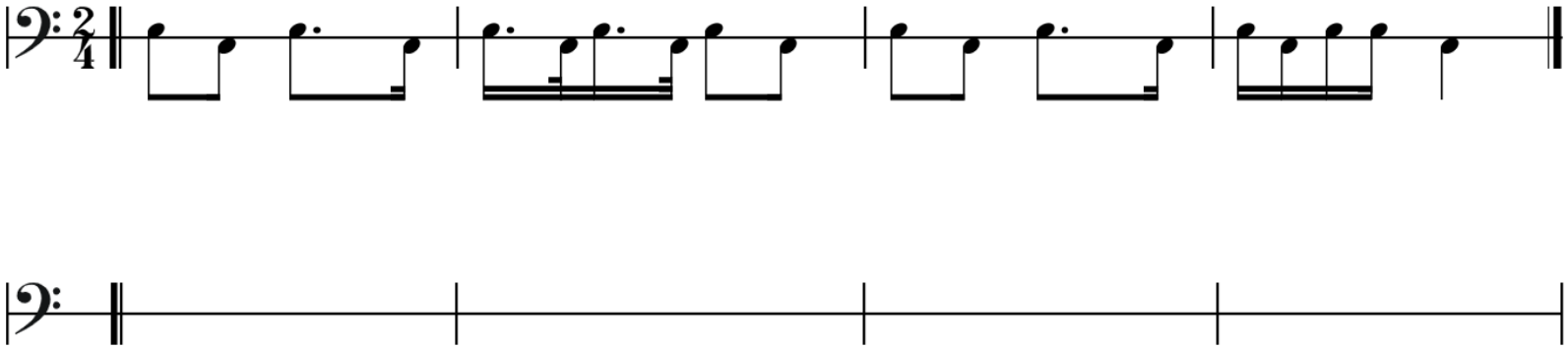

7 Copy the following line of music onto the blank stave provided.

/4

TOTAL **/44**